VIDYA SHREE ACADEMY
SR. SEC. SCHOOL

VSA — A Real English Medium School

Little Steps — Pre Primary wing of VSA

An English Medium Co.Ed. School | Science & Commerce

W : www.vsajaipur.com | E : vsajaipur@gmail.com M. : +91 9460356652, 8058999828

Add. : 84, Krishna Vihar, Behind Narayan Niwas, Gopalpura Bypass, Jaipur - 302015

/vsajaipur | /vsajaipur | /vidyashreeacademy | /vsa_jaipur

Subject - Maths Class- I Topic- Addition up to 10

14/7 HW

Starting Addition

Exercise-1

Use **Cordova Smart Class Software** on the **smart board** in class to do Exercise.

Count and add. The first one has been done for you.

1. and is
2 + 3 = 5

2. and is
2 + 1 = 3

3. and is
3 + 1 = 4

4. and is
8 + 2 = 10

5. and is
3 + 4 = 7

14/7 H-W

Exercise-2

Use **Cordova Smart Class Software** on the **smart board** in class to do Exercise.

Help me add on the number line.

1. 0 1 2 3 4 5 6 7 8 9 10

3 + 3 = 6

2. 0 1 2 3 4 5 6 7 8 9 10

7 + 1 = 8

3. 0 1 2 3 4 5 6 7 8 9 10

2 + 8 = 10

Scanned by CamScanner