# VIDYA SHREE ACADEMY
## SR. SEC. SCHOOL

VSA — A Real English Medium School

Little Steps — Pre Primary wing of VSA

An English Medium Co.Ed. School | Science & Commerce

W : www.vsajaipur.com | E : vsajaipur@gmail.com M. : +91 9460356652, 8058999828

Add. : 84, Krishna Vihar, Behind Narayan Niwas, Gopalpura Bypass, Jaipur - 302015

/vsajaipur | /vsajaipur | /vidyashreeacademy | /vsa_jaipur


Subject - Maths Class - Prep. Topic - After/before/between numbers

| Before | After | Between |
|---|---|---|
| 5 | 1 | 2 ___ 4 |
| 7 | 4 | 6 ___ 8 |
| 9 | 3 | 1 ___ 3 |
| 6 | 8 | 3 ___ 5 |

**Circle the biggest number :**

88 44 22

**Circle the smallest number :**

9 91 81

**Put the sign >, <, =**

9 ◇ 2

6 ◇ 6

14 ◇ 24

35 ◇ 15



| Before | After | Between |
|---|---|---|
| ___ 6 | 8 ◇ | 7 ___ 9 |
| ___ 4 | 9 ◇ | 2 ___ 4 |
| ___ 3 | 5 ◇ | 8 ___ 10 |
| ___ 2 | 7 ◇ | 0 ___ 2 |

**Circle the biggest number :**

77 27 37

**Circle the smallest number :**

51 15 25

**Put the sign >, <, =**

8 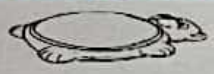 18

10 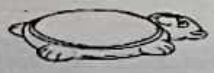 10

26 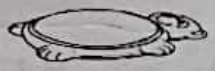 62

30 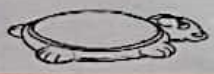 13



Scanned by CamScanner